Learning About Energy Pyramids

When an organism in an ecosystem eats food, it obtains energy. The organism uses some of this energy from food to move, grow, reproduce and carry out other life activities. This means that only some of the energy will be available to the next organism in the food web.

A diagram called an energy pyramid shows the transfer of energy through a food chain. The most energy is available at the producer level. At each level in the pyramid, there is less available energy than at the level below.

In general, only about 10 percent of the energy contained in one level of a food web is transferred to the next, higher, level. The other 90 percent of the energy is used in life processes. Because of this most food webs only have three or four feeding levels.

Each level of the pyramid is called a trophic level. Trophic means nutrition or feeding. Producers are called autotrophs – *auto* meaning self. So they are "self feeding". Consumers are called heterotrophs – *hetero* meaning other. So consumers feed on other organisms or "other feeding".

The first level of an energy pyramid is the producer or autotroph. If we have a fantasy ecosystem and say that the producers have 1000 units of energy (kilocalories – kcal) what amount of energy could be transferred to all the other consumers (heterotrophs)?

Producer's Energy		Energy transferred to the Primary Consumer
	X .10	

Primary Consumer's Energy		Energy transferred to the Secondary Consumer
	X .10	

Secondary Consumer's Energy		Energy transferred to the Tertiary Consumer
	X .10	

Materials: Energy Pyramid to cut out, colored pencil

What To Do:

1. DO NOT cut out the pyramid until you are finish with these instructions.
2. There are four sides on your pyramid. Each side will have different information placed on it.
3. Label each level of the <u>first</u> pyramid side with th following terms as you move up the pyramid: producer, primary consumer, secondary consum tertiary consumer.
4. Place the amount of energy available for each lev from your previous calculations.
5. Label each level of the <u>second</u> pyramid side with the following terms as you move up the pyramic plants, herbivores, carnivores, top carnivores.
6. Label each level of the third pyramid side with th following terms as you move up the pyramid: autotroph, 1st order heterotroph, 2nd order heterotroph, 3rd order heterotroph.
7. Draw a picture of what might belong in each leve
   1st: flowers, trees, grass algae
   2nd: caterpillars, cows, grasshoppers, beetles
   3rd: humans, birds, frogs
   4th lions, dogs, snakes
8. Shade the first level (bottom) of each side green.
9. Shade the second level of each side yellow.
10. Shade the third level of each side blue.
11. Shade the fourth (top) level of each side red.
12. Cut out the pyramid and fold on the lines radiating from the center and stand it up.

13. Answer the questions on the next page and then glue the flat pyramid to page 81.

Questions:

1. What are three terms used to describe organisms such as trees? _____
2. What are three terms used to describe organisms such as cows? _____
3. What are three terms used to describe organisms such as humans? _____
4. What are three terms used to describe organisms such as lions? _____
5. What do autotrophs eat? _____
6. What do heterotrophs eat? _____
7.

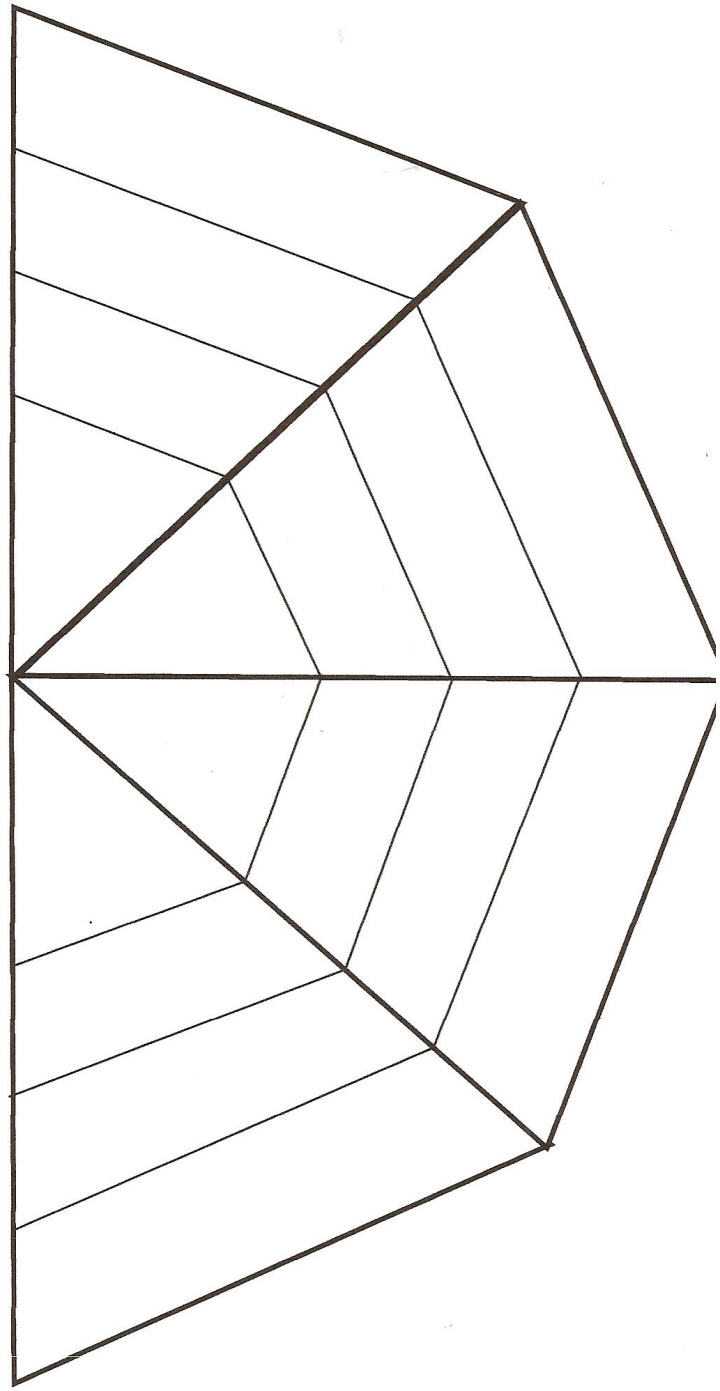

What happens to the amount of energy in the pyramid as it moves through the different levels? _____
8. Do organisms always stay in the same level? _____

   Explain your answer. _____

   _____

Watch the two short videos about Tropic Levels and Energy Pyramids from www.missdoctorbailer.com

Write down something you learned.

_____

_____

Name _____ period _____

EXIT TICKET

Learning About Energy Pyramids

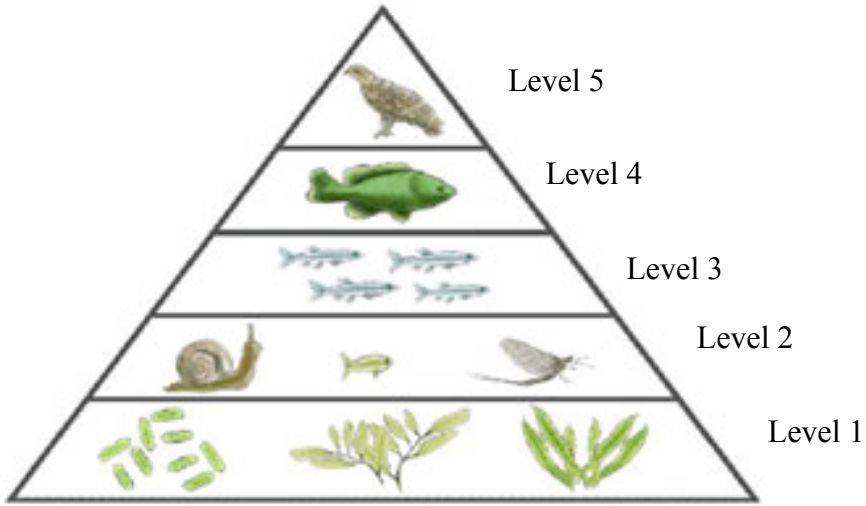

1. On which level of the energy pyramid above will you find autotrophs?

A. Level 5 C. Level 2
B. Level 3 D. Level 1

2. On which level will you find the top carnivores?

A. Level 5 C. Level 2
B. Level 3 D. Level 1

3. What happens to the amount of energy in the pyramid as it moves up through the different levels?

A. It increases C. It stays the same
B. It decreases D. It decreases and then increases

82

Name _____ period _____

EXIT TICKET

Learning About Energy Pyramids

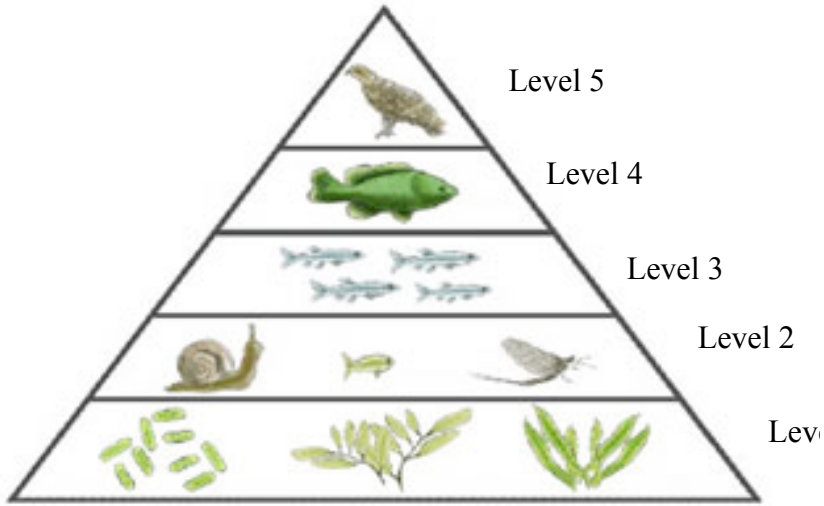

1. On which level of the energy pyramid above will y find autotrophs?

A. Level 5 C. Level 2
B. Level 3 D. Level 1

2. On which level will you find the top carnivores?

A. Level 5 C. Level 2
B. Level 3 D. Level 1

3. What happens to the amount of energy in the pyramid as it moves up through the different levels

A. It increases C. It stays the same
B. It decreases D. It decreases and then increa